Routine Patterns and Graphs Practice #3

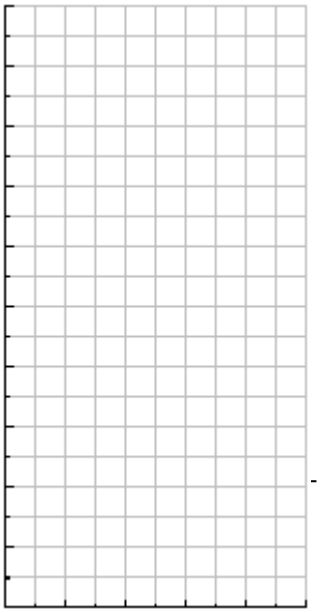

1. A house painter charges $300 plus $175 for each day's work.

   Complete the table below and graph the result to the right.

Days	1	2	3	4	…	8
Cost ($)						

2.

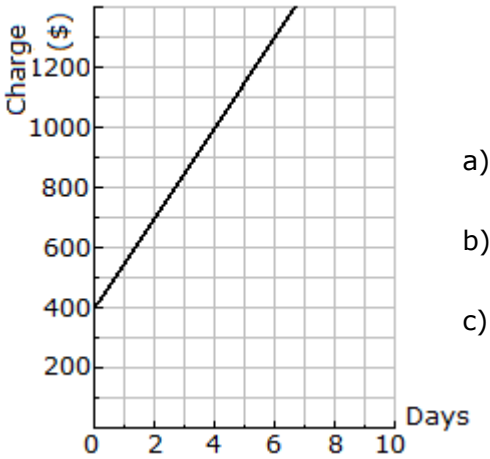

Below is the graph of another painter's charges.

a) How much do you get for $1000? .....

b) What is the daily charge? .....

c) Write an equation for the charge rate:

.....

3.

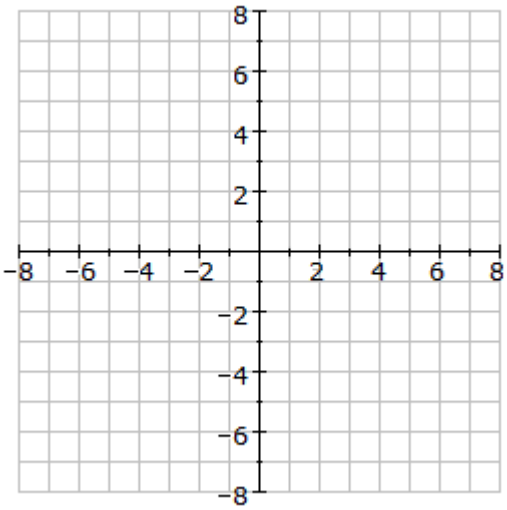

Draw the lines on the grid below:

   a) $y = x + 6$

   b) $y = \frac{1}{4}x + 2$

   c) $y = 0$

   d) $y = -4x - 2$

4.

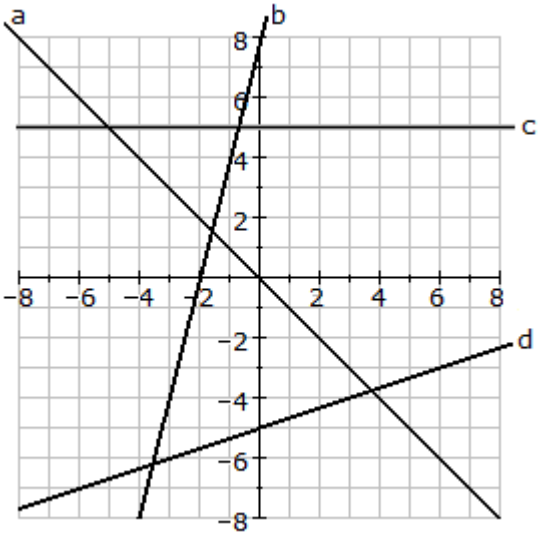

Write the equations for these lines:

a) .....

b) .....

c) .....

d) .....

MAN vs MATHS 2021

Answers: Routine Patterns and Graphs Practice #3

1.

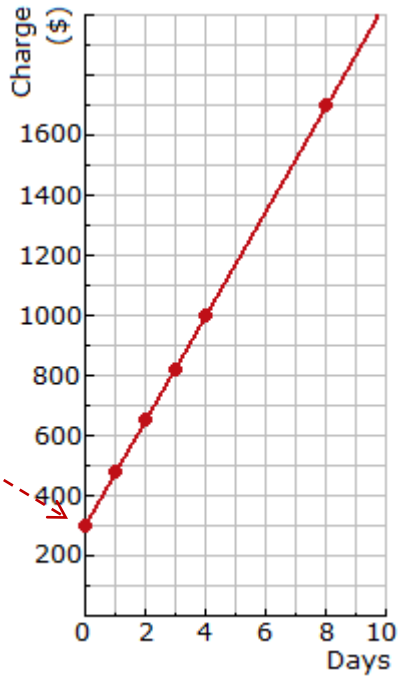

A house painter charges $300 plus $175 for each day's work.

   Complete the table below and graph the result to the right.

Days	1	2	3	4	...	8
Cost ($)	**475**	**650**	**825**	**1000**		**1700**

2.

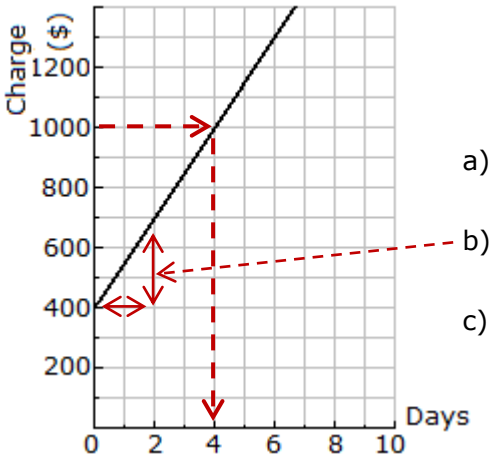

Below is the graph of another painter's charges.

a) How much do you get for $1000? **4 days work**

b) What is the daily charge? $300 ÷ 2 days = **$150 a day**

c) Write an equation for the charge rate:

charge = $400 + $150 × days

$ = 150D + 400

3.

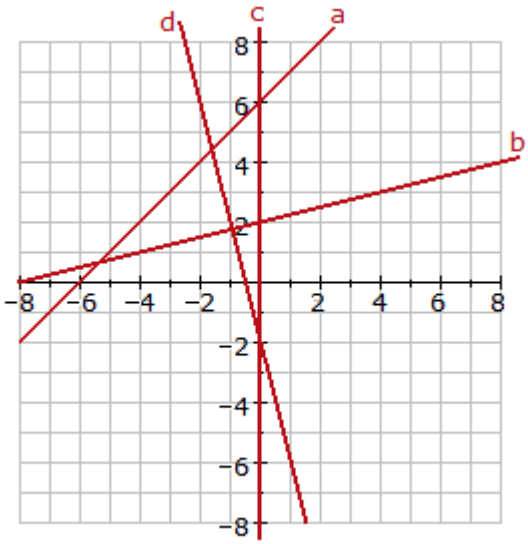

Draw the lines on the grid below:

   a) $y = x + 6$

   b) $y = \frac{1}{4}x + 2$

   c) $x = 0$

   d) $y = -4x - 2$

4.

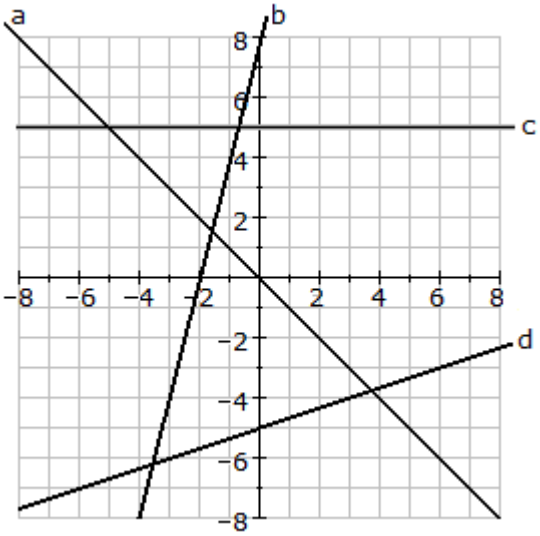

Write the equations for these lines:

a) $y = -x$ (or $-1x$)

b) $y = 4x + 8$

c) $y = 5$

d) $y = \frac{1}{3}x - 5$

MAN vs MATHS 2021